SALT DAMAGE

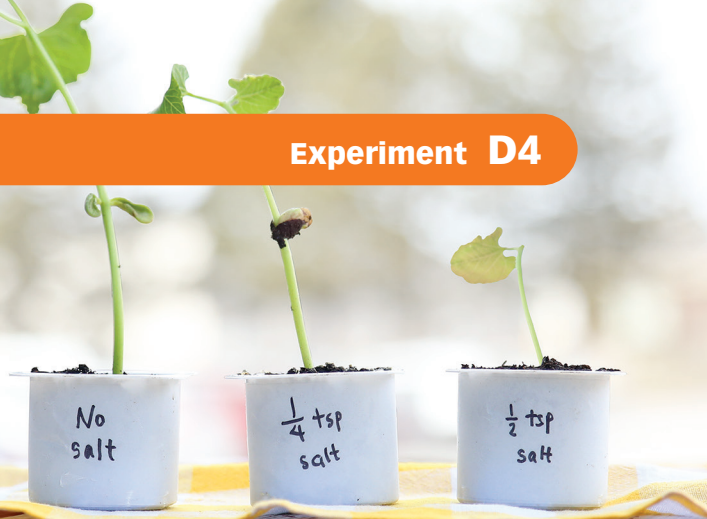

Record the height of the plants in millimetres.

Plant Growth Chart

Day \ Plant	A No salt	B $\frac{1}{4}$ tsp salt	C $\frac{1}{2}$ tsp salt
1	mm	mm	mm

Which plant showed

a. the greatest gain in height? _____

b. the least gain in height? _____

What conclusion can you make from the chart above?

_____

_____