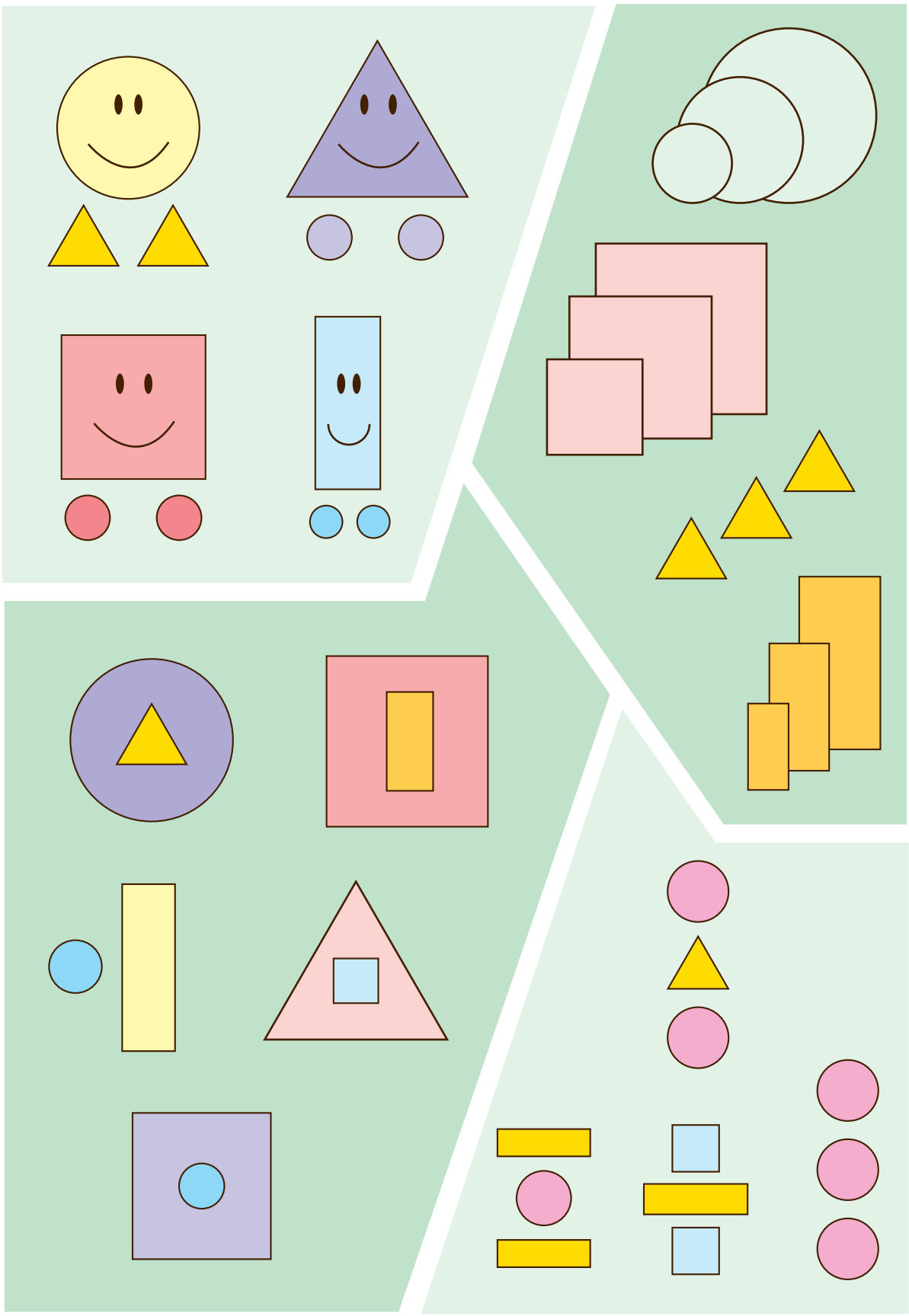

A. Cross out ✗ the set that does not have the same pattern in each group.

B. Look at each group of shapes. Write the letters to put the shapes in order.

1.

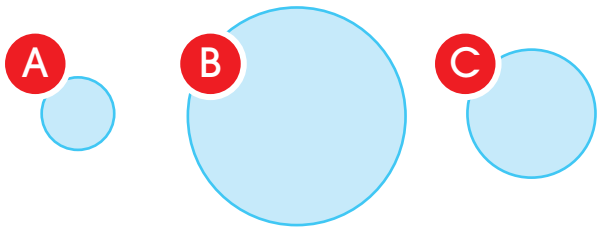

big to small:

_____ , _____ , _____

2.

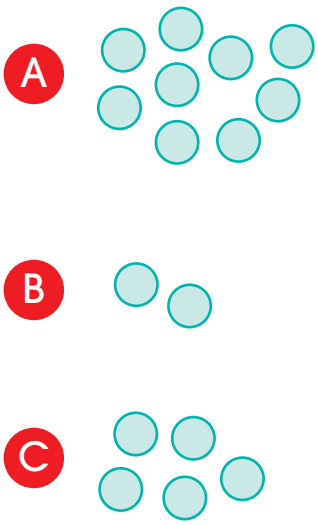

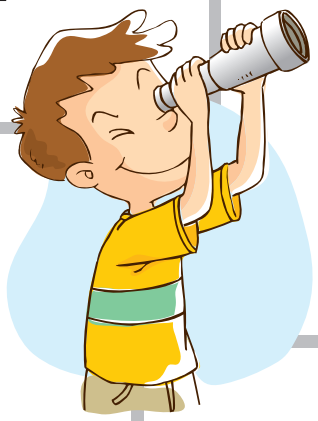

most to fewest:

_____ , _____ , _____

3.

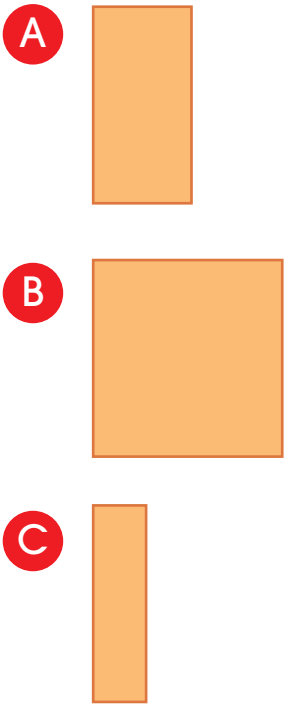

wide to narrow:

_____ , _____ , _____

4.

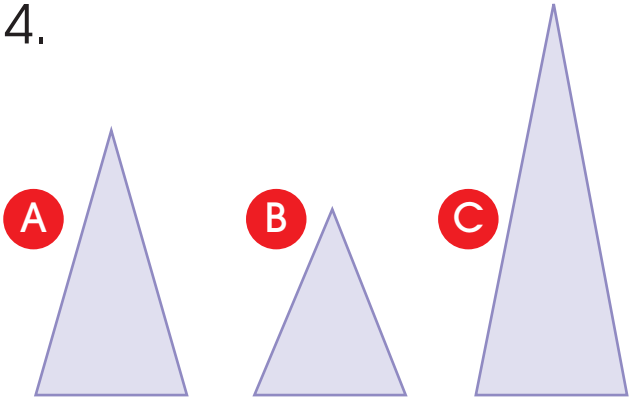

tall to short:

_____ , _____ , _____

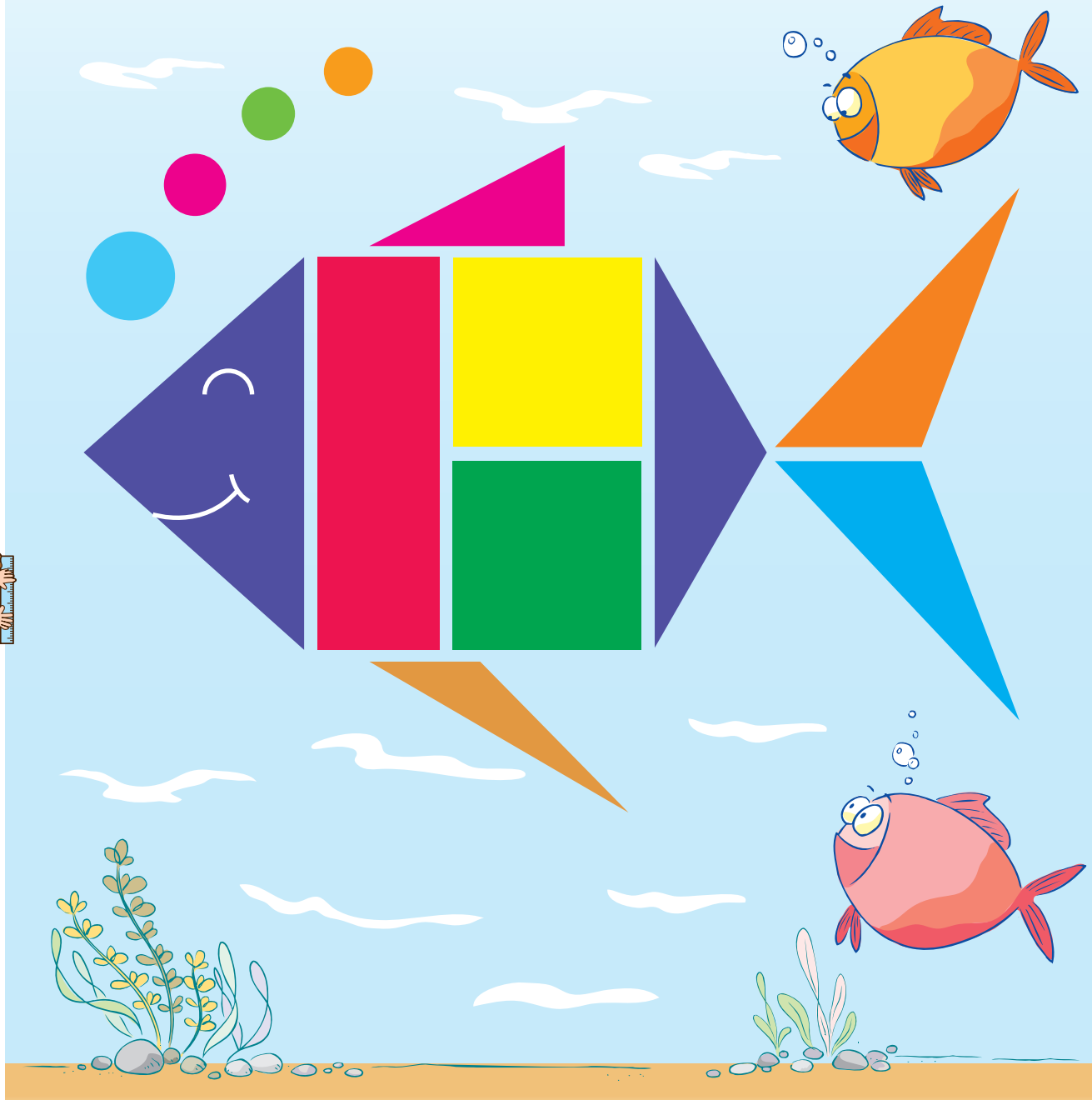

C. Count and write the number of shapes.

Number of Shapes

△ : _____ ▢ : _____

○ : _____ ▭ : _____

Total

D. Colour the correct way of measuring the items with stickers. Then write the length of each item.

1.

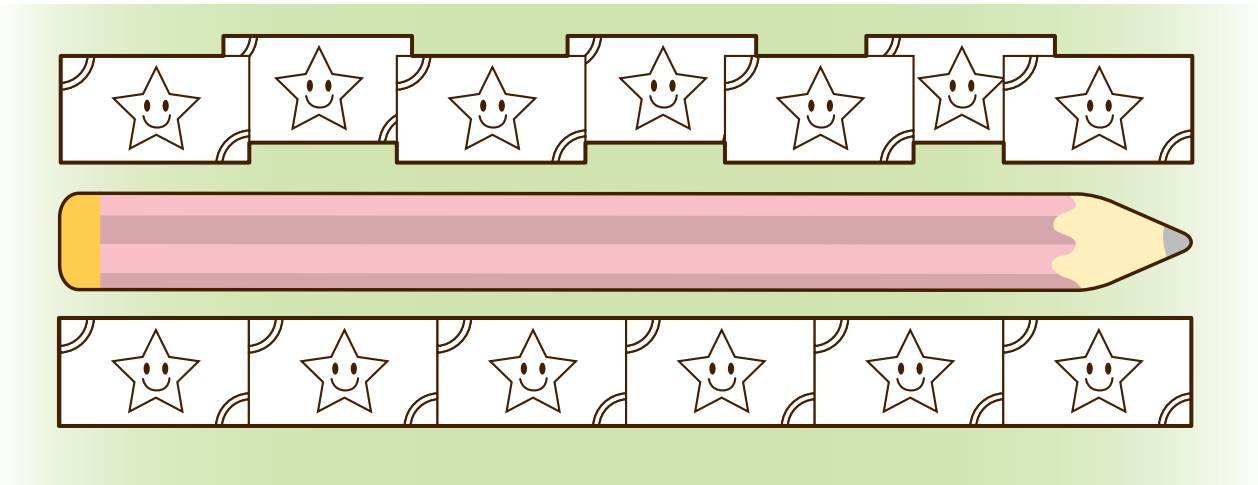

2.

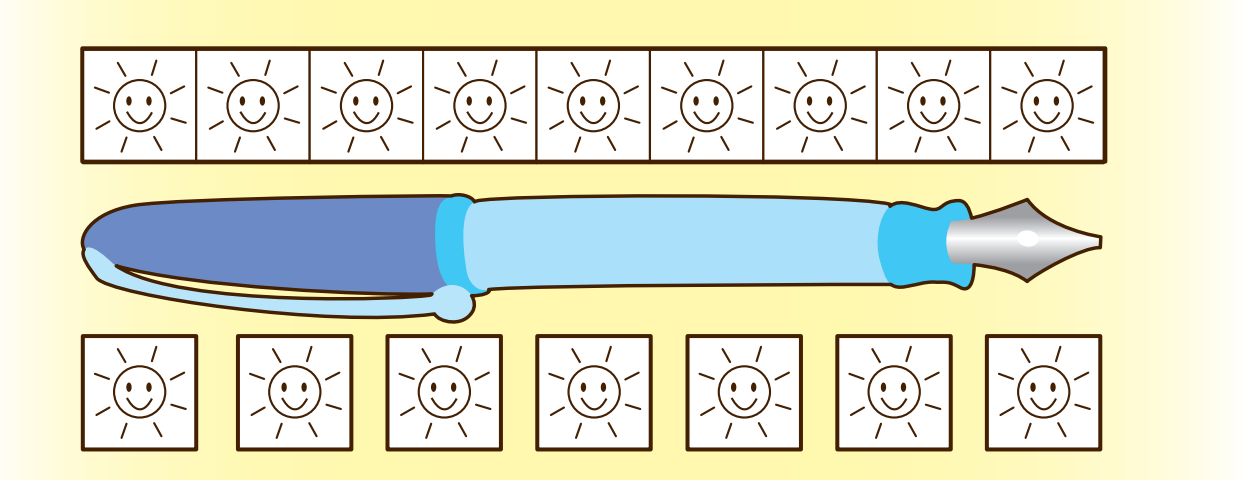

3.

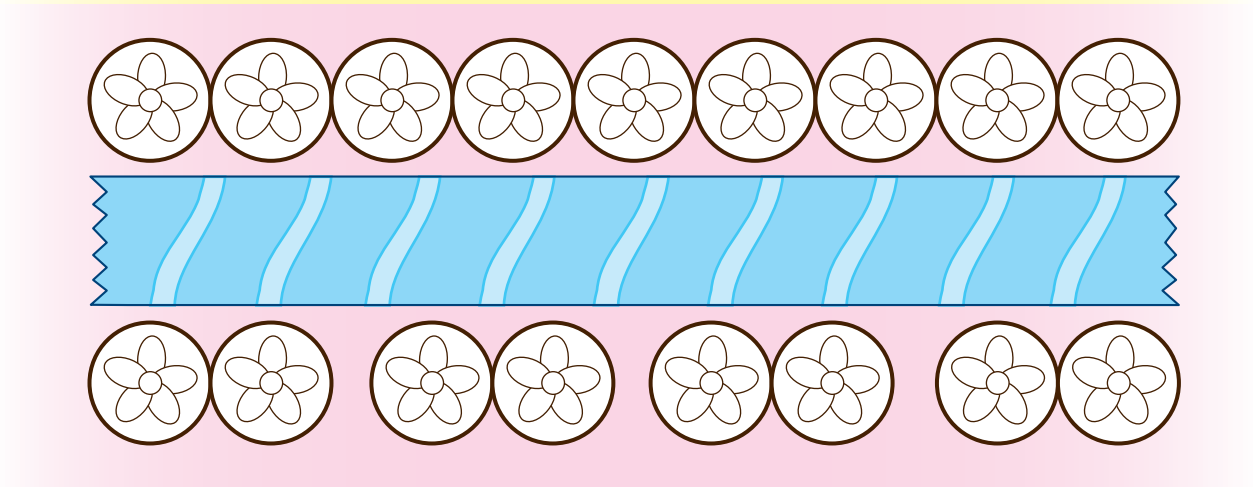

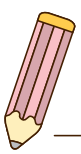

about

_____ 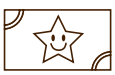 long

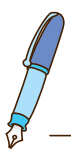

about

_____ 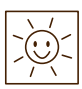 long

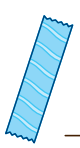

about

_____ 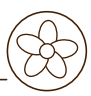 long